Jungle and Rainforest I Spy and Add to 20

Count the number of each type of jungle and rainforest pictures needed in the addition number sentence. Write the numbers in the boxes to create and solve an addition number sentence.

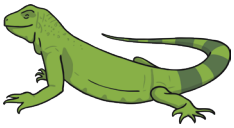

___ + 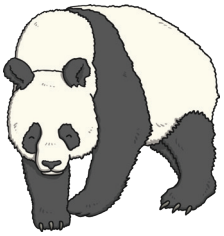 ___ = ___

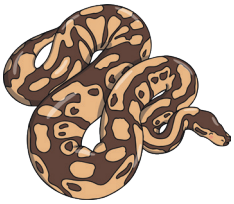

___ + 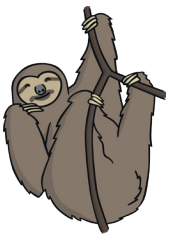 ___ = ___

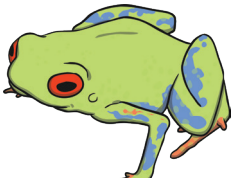

___ + 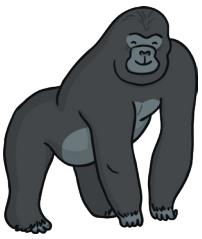 ___ = ___

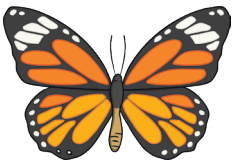

___ + 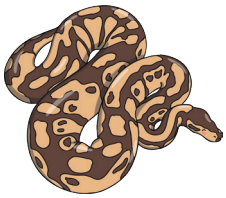 ___ = ___

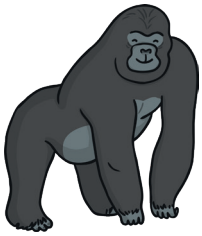

___ + 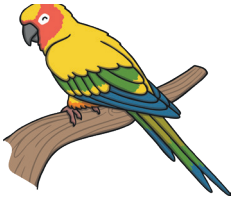 ___ = ___

Jungle and Rainforest I Spy and Add to 20 **Answers**

Count the number of each type of jungle and rainforest pictures needed in the addition number sentence. Write the numbers in the boxes to create and solve an addition number sentence.

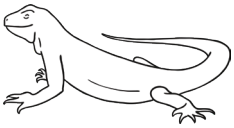

6 + 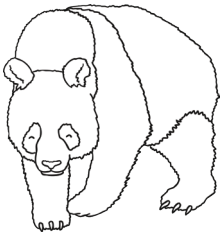 2 = 8

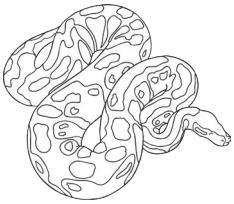

7 + 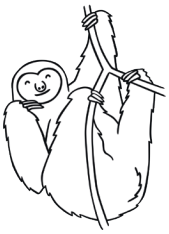 5 = 12

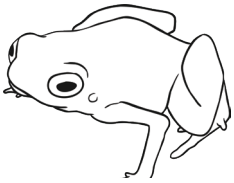

12 + 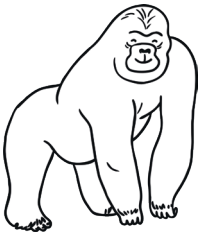 1 = 13

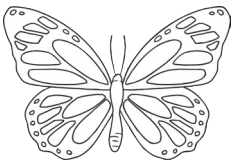

10 + 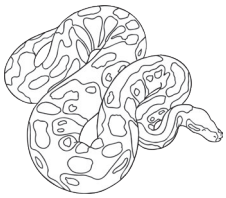 7 = 17

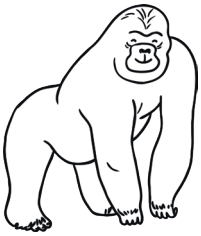

1 + 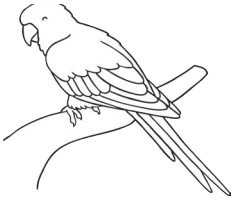 18 = 19